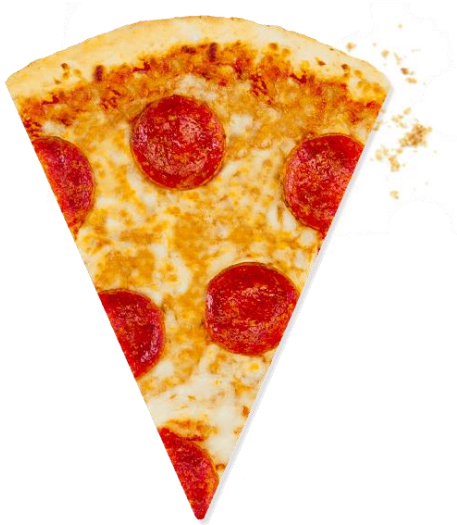

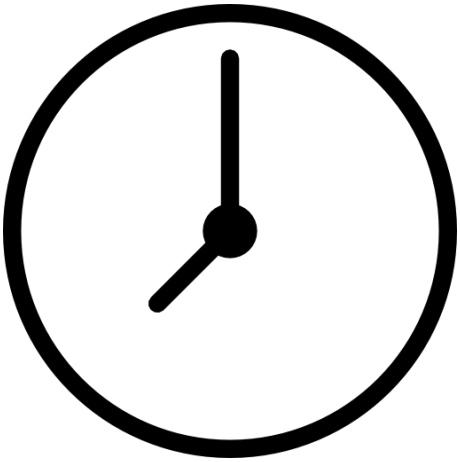

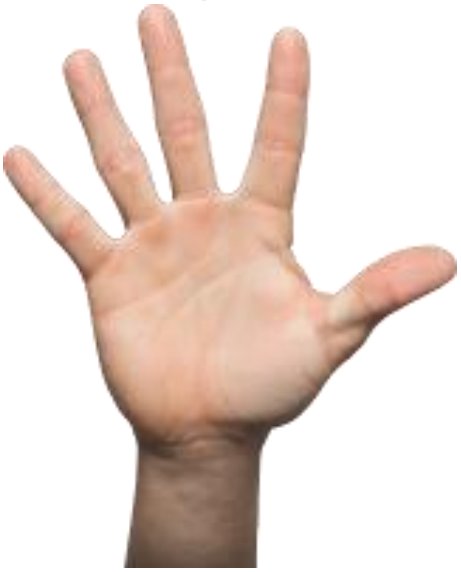

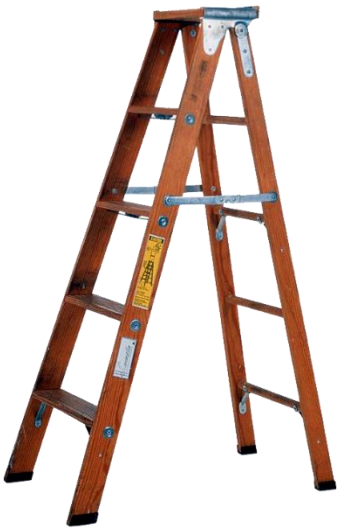

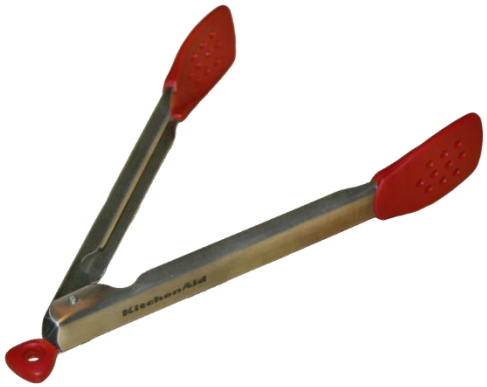

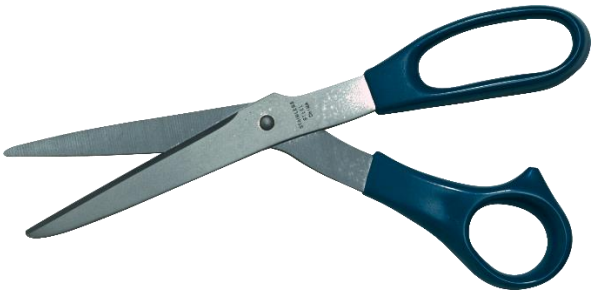

Look at each picture. Find and mark the angles when you see them.

Draw the following angles.

Draw a right angle.

Draw an angle less than a right angle.

Draw an angle more than a right angle.

Directions: *There are four types of angles: acute, right, obtuse, and straight. Measure the following angles using the protractor provided. Then name the type of angle.*

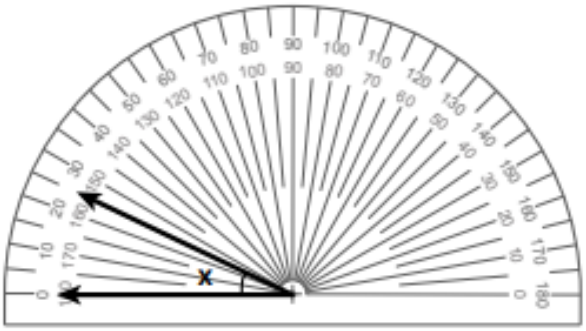

x: _____ **Angle type:** _____

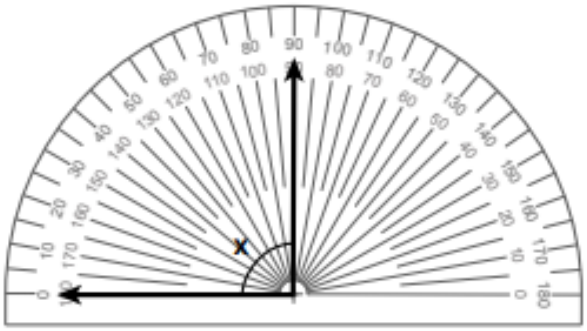

x: _____ **Angle type:** _____

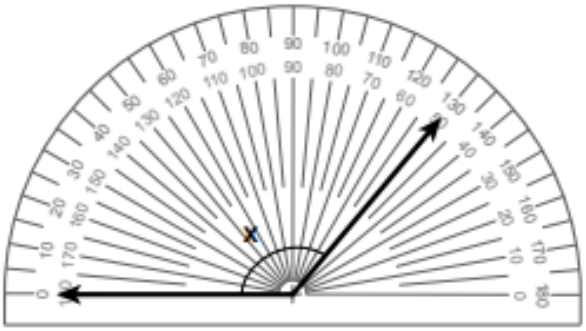

x: _____ **Angle type:** _____

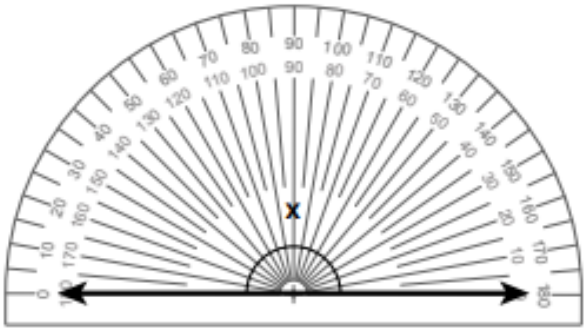

x: _____ **Angle type:** _____

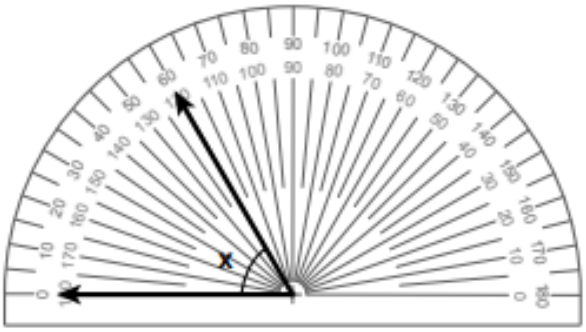

x: _____ **Angle type:** _____

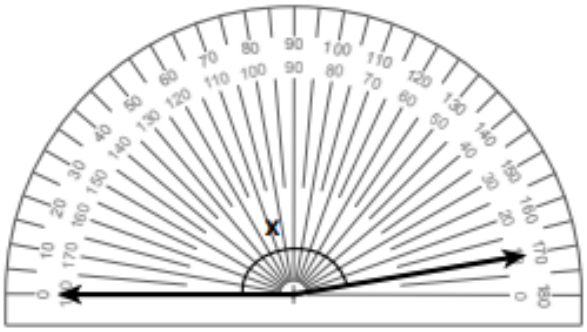

x: _____ **Angle type:** _____